Telling the Time

Write down the time each clock is showing on the line underneath.

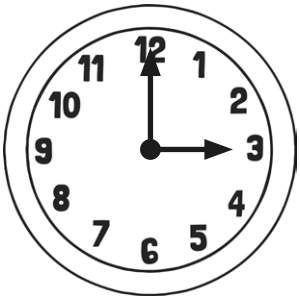

_____

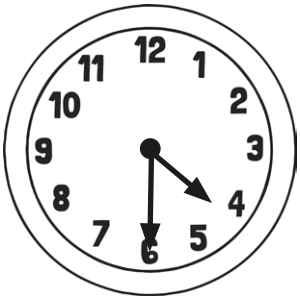

_____

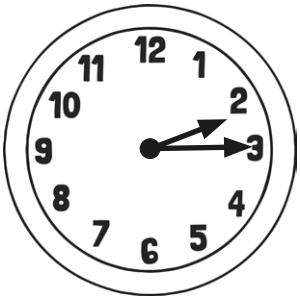

_____

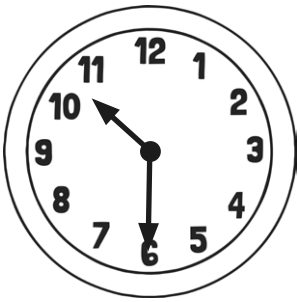

_____

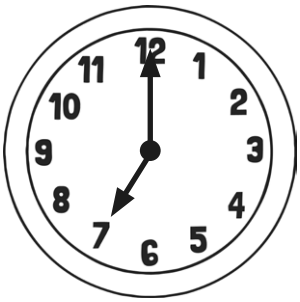

_____

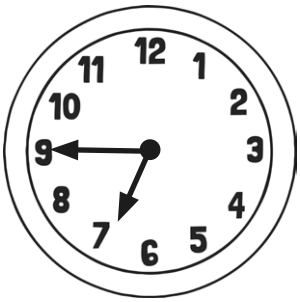

_____

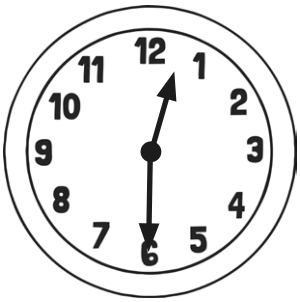

_____

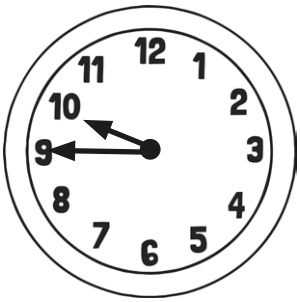

_____

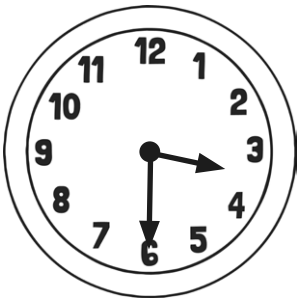

_____

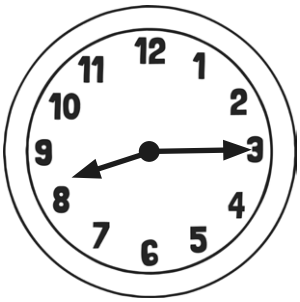

_____

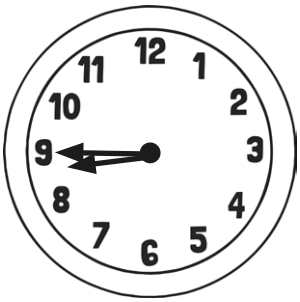

_____

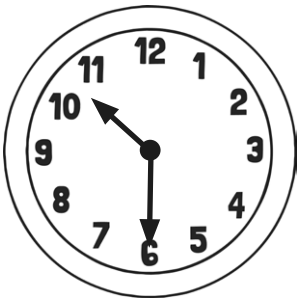

_____